Litres

Year 2 - Week 11 Day 1

1 How much water is in each bucket?

a)

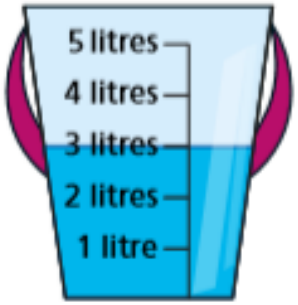

b)

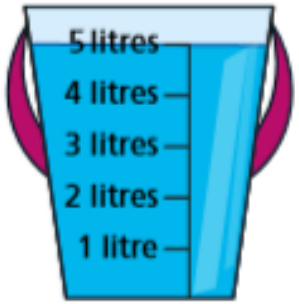

☐ l ☐ l

2 Each of these barrels holds 20 l.

How much water is in each barrel?

a)

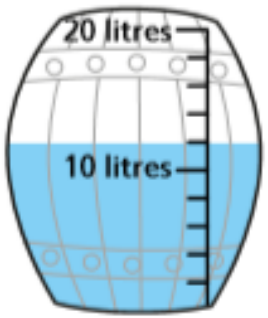

b)

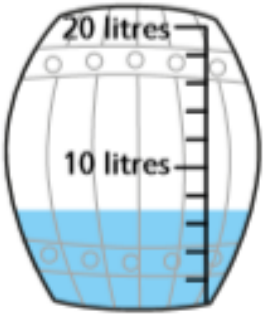

☐ l ☐ l

3

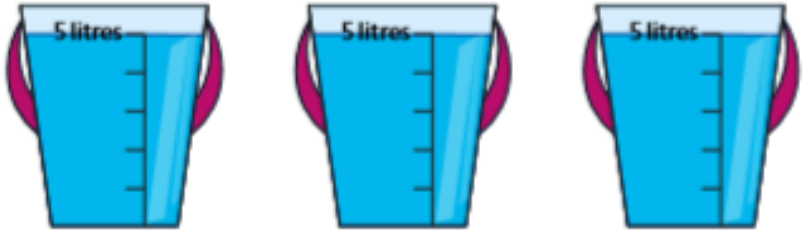

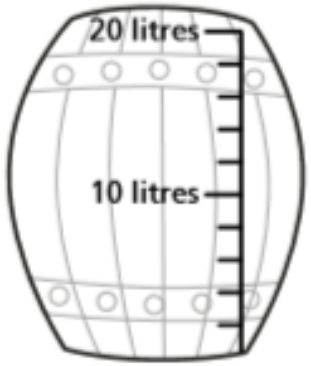

Tommy has 3 full buckets of water.

Each bucket contains 5 l of water.

Tommy pours all the water into the barrel.

Show where the water will reach in the barrel.

4 Milk is sold in 5 l and 2 l cartons.

How much milk is there altogether?

a)

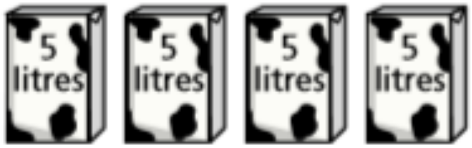

☐ l

© White Rose Maths 2020

b) 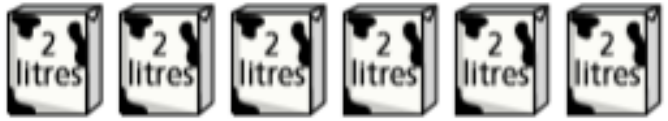

Year 2 - Week 11 Day 1

l

5

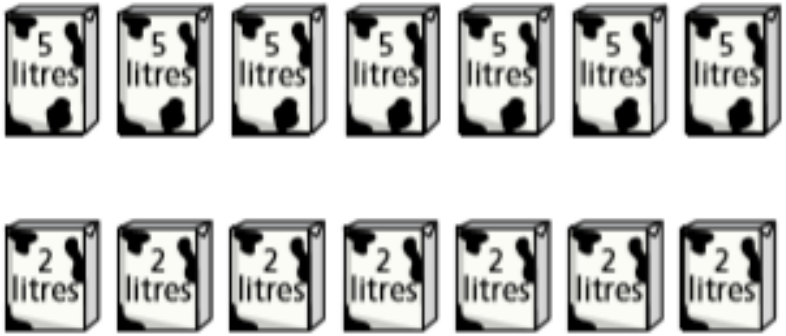

Tick the cartons to show 36 l of milk.

6

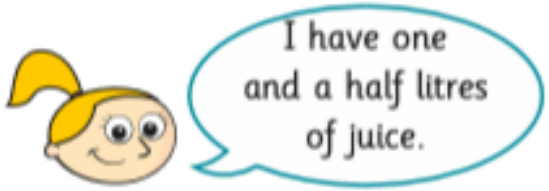

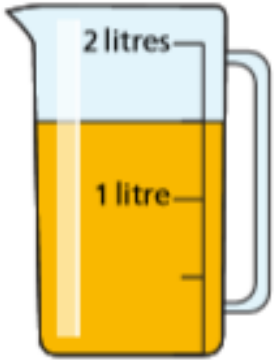

Eva fills a measuring jug with juice.

The jug holds 2 l when full.

Do you agree with Eva? _____

Explain your answer.

7

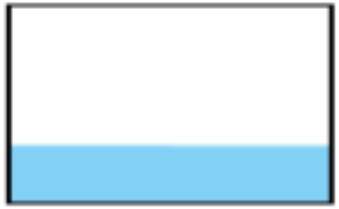

Kim puts 30 l of water into an empty fish tank.

Kim pours another 30 l into the same tank.

Draw a line on the tank to show where you think the water will come to now.

8 How would you measure the capacity of each object?

Tick litres or millilitres.

Object	Litres	Millilitres
bath		
mug		
spoon		
teapot		
swimming pool		

Talk about your answers.

© White Rose Maths 2020

Temperature

Year 2 - Week 11 Day 2

1 Write the temperature shown on each thermometer.

a)

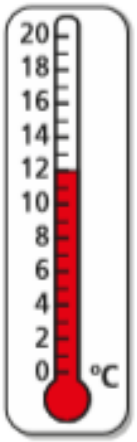

°C

b)

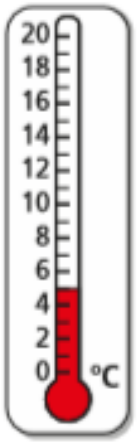

°C

2 Write the temperature shown on each thermometer.

a)

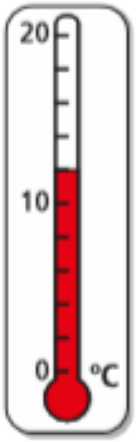

°C

b)

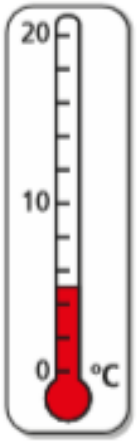

°C

3

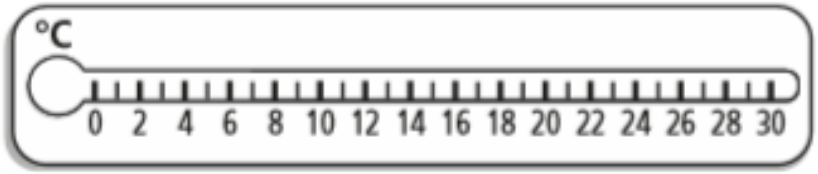

Draw an arrow to each temperature on the thermometer.

10° 17° 29°

4

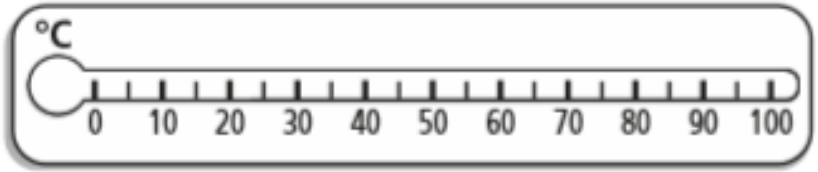

a) Draw an arrow to each temperature on the thermometer.

85°C 60°C 35°C

b) Where would you label 99°C on the thermometer?

© White Rose Maths 2020

Year 2 - Week 11 Day 2

5 Put these temperatures in order from coldest to hottest.

26°C 43°C 19°C 7°C

_____

6 Miss Trent is boiling some water.

She measures the temperature at different times.

Write the temperature of the water each time.

a)

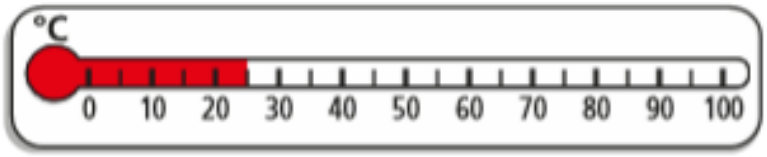

[ ] °C

b)

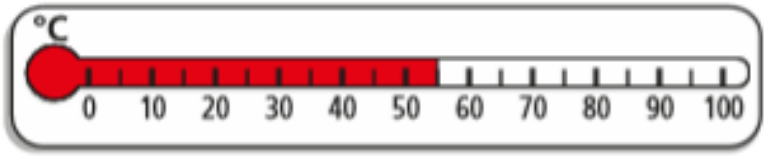

[ ] °C

c)

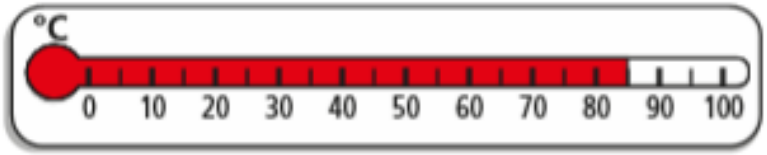

[ ] °C

7

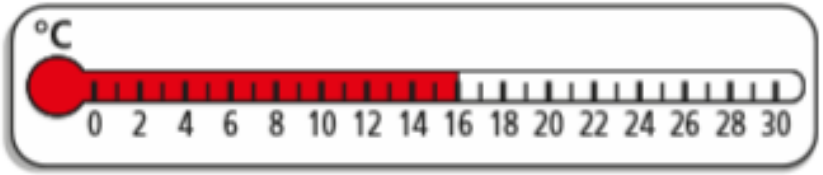

The thermometer shows the temperature in London.

The temperature rises by 5 degrees.

Draw a line on the thermometer to show the new temperature.

8 The table shows the temperature in some cities around the world on 1 June.

New York	Paris	Dubai	Sydney
18°C	2°C	43°C	27°C

a) Which city is the hottest?

_____

b) Which city is the coldest?

_____

c) How many degrees colder is it in New York than in Sydney?

[ ] °C

© White Rose Maths 2020

O'clock and half past

Year 2 - Week 11 Day 3

1 Match the clocks to the times.

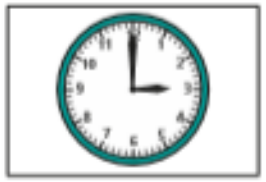

7 o'clock

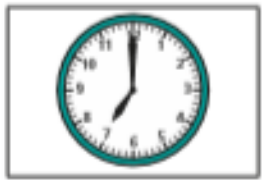

3 o'clock

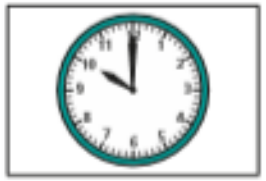

12 o'clock

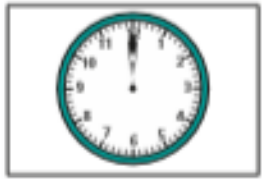

10 o'clock

Complete the sentence.

At o'clock, the minute hand points to _____

2 Match the clocks to the times.

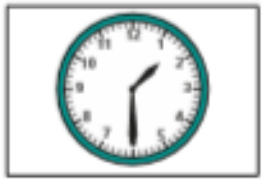

half past 4

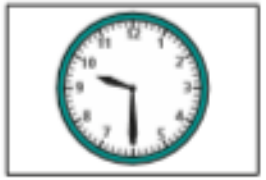

half past 1

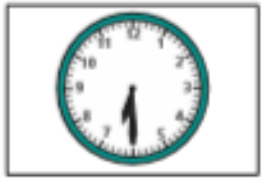

half past 9

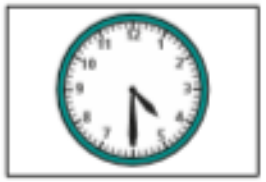

half past 6

Complete the sentence.

At half past, the minute hand points to _____

© White Rose Maths 2020

Year 2 - Week 11 Day 3

3

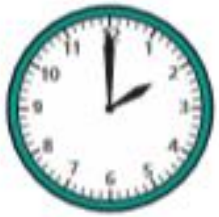

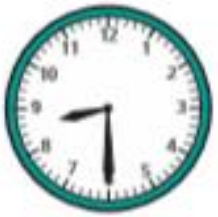

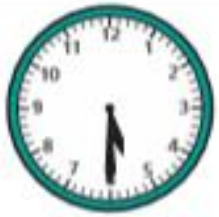

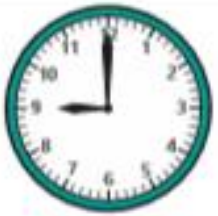

Write the time shown on each clock.
Use the word bank to help you.

o'clock | half past

4 Draw hands to show the time on each clock.

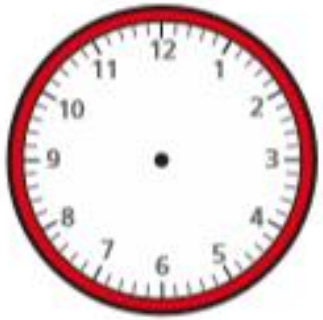

half past 11

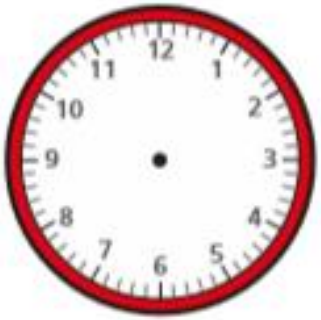

half past 3

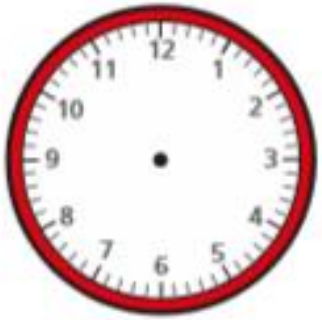

4 o'clock

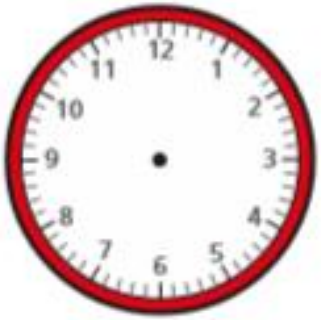

1 o'clock

5 Circle to show whether each sentence is true or false.

a)

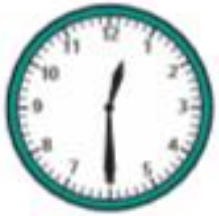

The clock shows 6 o'clock.

true **false**

b)

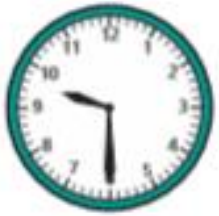

The clock shows half past 10

true **false**

c)

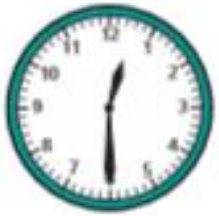

The clock shows half past 12

true **false**

Compare answers with a partner.

© White Rose Maths 2020

Quarter past and quarter to

Year 2 - Week 11 Day 4

1 Match the clocks to the times.

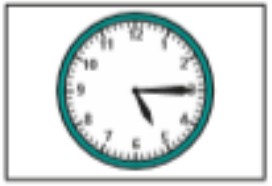

quarter past 1

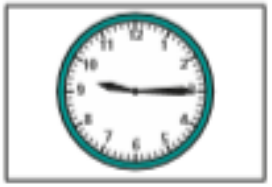

quarter past 12

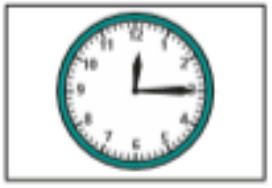

quarter past 9

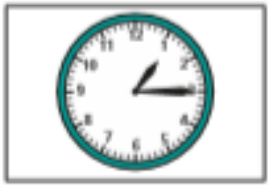

quarter past 5

Complete the sentence.

At quarter past, the minute hand points to ☐

2 Match the clocks to the times.

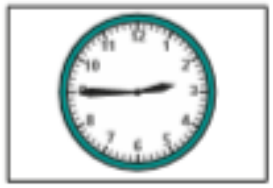

quarter to 10

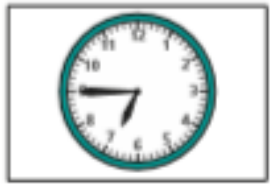

quarter to 1

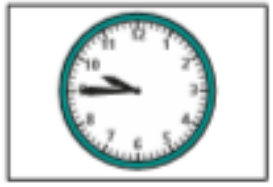

quarter to 7

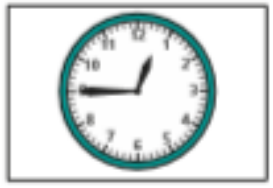

quarter to 3

Complete the sentence.

At quarter to, the minute hand points to ☐

© White Rose Maths 2020

Year 2 - Week 11 Day 4

3

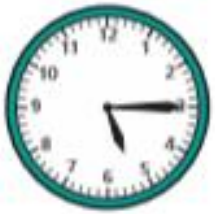

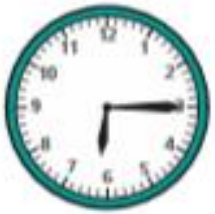

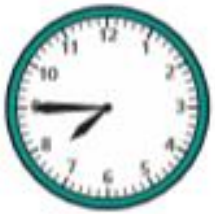

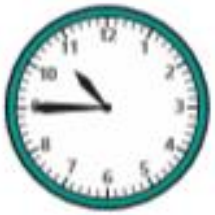

Write the time shown on each clock.

Use the word bank to help you.

quarter to | quarter past

4 Draw hands to show the time on each clock.

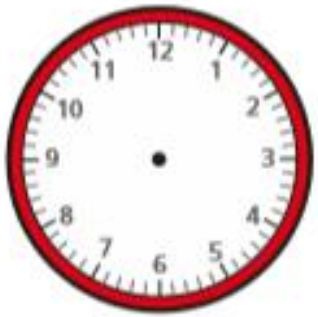

quarter past 11

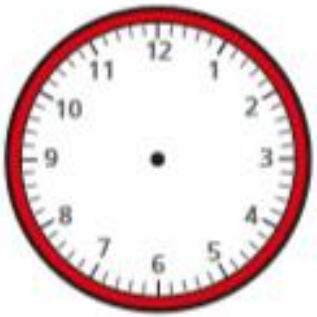

quarter past 3

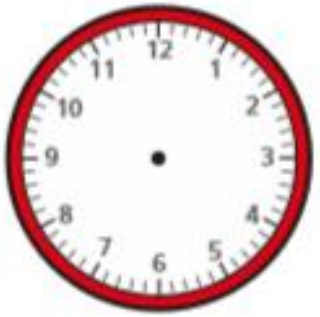

quarter to 4

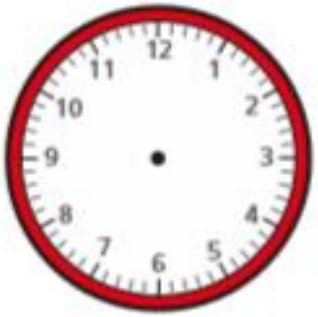

quarter to 1

5 The clocks have no numerals.

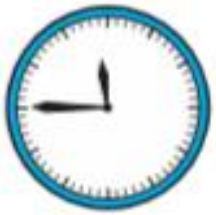

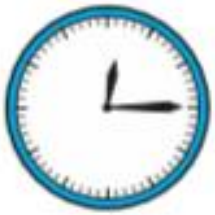

a)

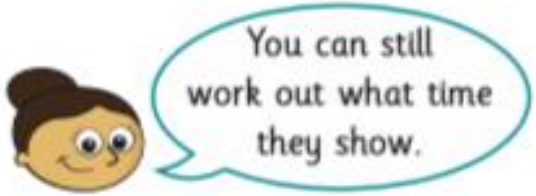

Why does Dora think this?

b) Write what time each clock shows.

© White Rose Maths 2020